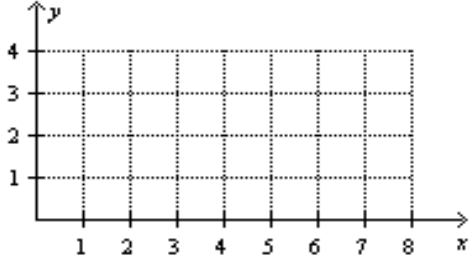

Solve a linear equation in one variable

1	2	3	4
5	6	7	8

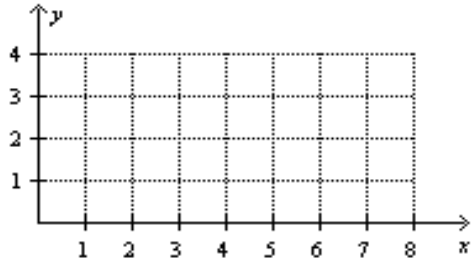

Add and subtract polynomials

1	2	3	4
5	6	7	8

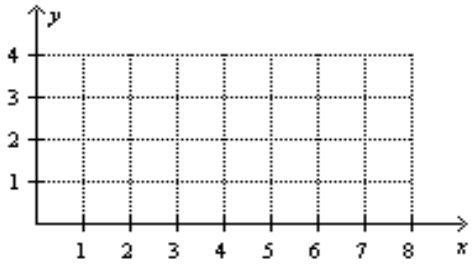

Solve a system of equations algebraically

1	2	3	4
5	6	7	8

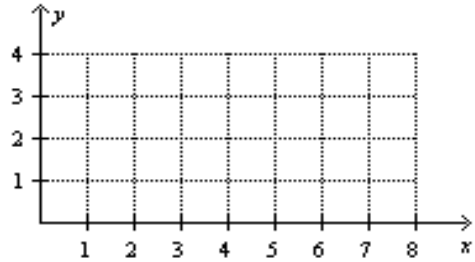

Solve a quadratic equation

1	2	3	4
5	6	7	8

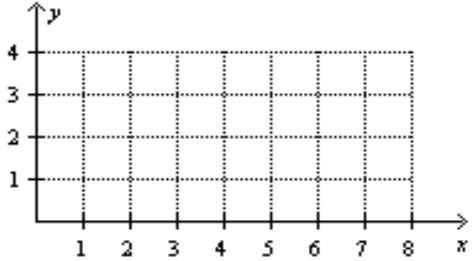

Graph a quadratic function

Solve a system of equations graphically

1	2	3	4
5	6	7	8

1	2	3	4
5	6	7	8

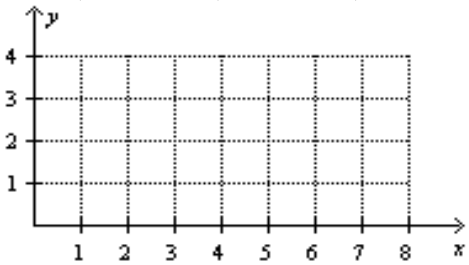

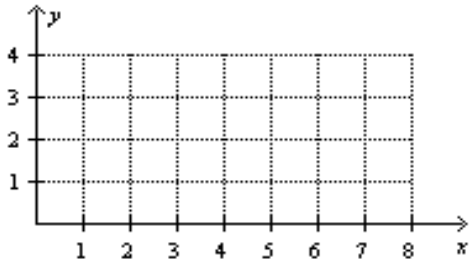

Graph a polynomial

Simplify an expression using the properties of exponents

1	2	3	4
5	6	7	8

1	2	3	4
5	6	7	8

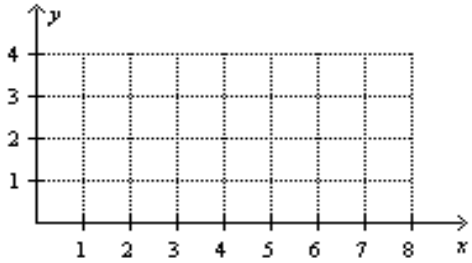